California State Polytechnic University, Pomona

CHM 3150 Organic Chemistry I, Dr. Laurie S. Starkey

Review questions for ACS exam (see also R/S quiz on Canvas)

1-6 Predict the major product(s) and describe the stereochemistry of the product(s) using choices A-E.

A) a single enantiomer
B) a racemate
C) a meso compound
D) an achiral product, but not meso
E) a mixture of diastereomers

1.

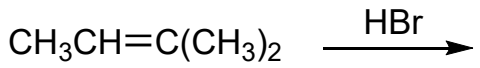

2.

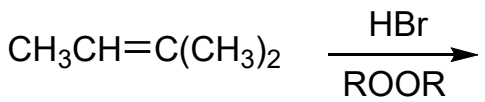

3.

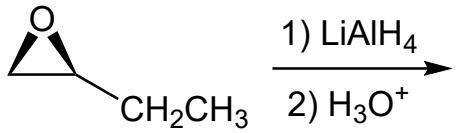

4.

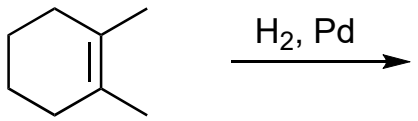

5.

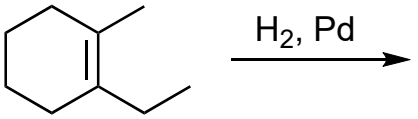

6.

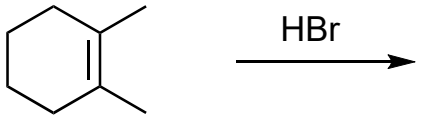

7. Which of the following is the enantiomer of the given compound?

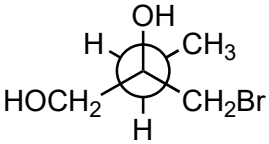

A)

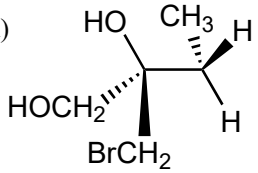

B)

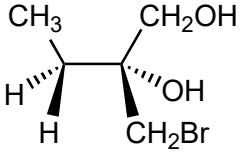

C)

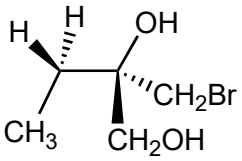

D)

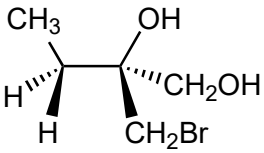

IUPAC name of given compound?