Which of the following is the FASTER reaction? Explain briefly.

I 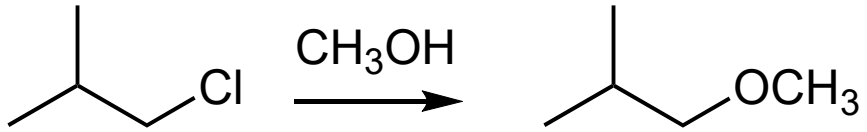

II 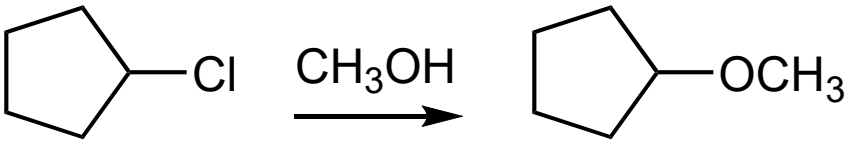

A) I is faster because this is less stable: 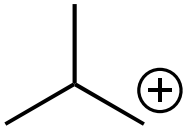

B) II is faster because this is more stable: 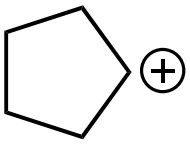

C) I is faster because LG has less sterics

D) II is faster because LG is allylic

E) neither reaction should be faster